සියලු හිමිකම් ඇවිරිණි / All Rights reserved

Provincial Department of Education NWP Provincial Department of Education NWP Provincial Department of Education NWP Provincial Department of Education - NWP

වයඹ පළාත් අධ්‍යාපන දෙපාර්තමේන්තුව
Provincial Department of Education - NWP

GIT | E | I

Second Term Test - Grade 12 - 2020

Index No : ..... General Information Technology I One Hour

- **Answer all questions.**
- **Underline the most suitable answer among given answers.**

1. Which of the following is **not** a main component of a computer?
   i. Live ware ii. Hard ware iii. Soft ware iv. Operating System

2. Nimal wants to insert a picture for a document from a printed book. For this which is the most suitable input device that he can use?
   i. Scanner ii. Light pen iii. Optical Mark Recognition iv. Mouse

3. A basic logic operation is?
   i. AND ii. NOR iii. XOR iv. NAND

4. Which of the following is the binary equivalent for decimal 123?
   i. 01011011_2 ii. 01111001_2 iii. 01111011_2 iv. 01011010_2

5. Data and instructions given by input devices are moved first across …… .
   i. Read Only Memory ii. Random Access Memory
   iii. Cashes memory iv. Memory registers

6. Which of the following is **not** an operating system software?
   i. Mac OS ii. Windows XP iii. MS Access iv. Ubuntu

7. Which of the following is the decimal equivalent for binary 10111010_2?
   i. 186 ii. 188 iii. 158 iv. 185

8. Select the answer which shows only data.
   a) Economic development speed of a country
   b) Characters, videos and audios
   c) The 30 mark obtained for Math's subject
   d) Number of cities of a country
   i. b and c ii. b, c and d iii. c and d iv. all a,b,c,d

9. After the customer brings the selected goods to the counter, the cashier inserts the prices and quantities of each good to the computer. Then the bill displays on the screen.
Select the correct answer that shows input, process and output of the above incident according to the correct order.
   i. Process the bill, insert the prices and quantities, and display the bill
   ii. Insert the prices and quantities, display the bill, and process the bill
   iii. Insert the quantity of the good, display the bill, process the bill
   iv. Insert the prices and quantities, process the bill, and display the bill

10. How many digits are used in a number system, when the base value is 5?
   i. 4 ii. 5 iii. 6 iv. 8

11. What will not effect for the quality and validity of information?
   i. Relevant ii. not timely iii. Complete iv. Accuracy

12. Select the device which is connected to the computer using the port PS2.
   i. Mouse ii. Printer iii. Router iv. Multi Media Projector

13. …… is the hardware specification which does not considered when purchasing a computer.
   i. Processor speed ii. Capacity of main memory
   iii. Resolution of the monitor iv. Operating system

14. What is the value of the digit A in hexa decimal $2AE_{16}$?
   i. 01 ii. 10 iii. 64 iv. 160

15. What is the short cut key to insert a new slide in a presentation?
   i. Ctrl + N ii. Ctrl + M iii. Ctrl + S iv. Ctrl + F

16. What is the file extension which is **not** used in word processing software?
   i. .docx ii. .ppt iii. .doc iv. .odt

17. Which of the following is an example for utility software?
   i. Word processing software ii. Antivirus software
   iii. Web browser iv. Presentation software

18. What is the device that does **not** use an embedded operating system.
   i. Drone cameras ii. Smart watches
   iii. Mobile phone iv. Laptop computer

19. If the character A represented as decimal 65 in ASCII coding system, what is the ASCII code for character E?
   i. 01000001 ii. 01000000 iii. 01000101 iv. 01000100

20. Which of the following combination can be used to move the text and graphics of programs running on a windows operating system?
   i. Cut and paste ii. Cut and copy
   iii. Delete and move iv. Copy and paste

21. X=A.B+B Y= $\overline{(A+B)}$ +A
Which shows X and Y values respectively, if A=1 and B=0 ?
i. 0 and 0 ii. 0 and 1 iii. 1 and 0 iv. 1 and 1

22. Consider the following statement.
A) Protecting data against viruses
B) Controlling disk drive and peripheral devices
C) Providing friendly user interface
Which of the following answer is represented function/ functions of operating system?
i. Only A ii. Only B iii. Only A and B iv. All A,B and C

23. What is the logic gate represented by the following truth table.
i. OR Gate ii. AND Gate
iii. NOT Gate iv. NAND Gate

A	B	F
0	0	0
0	1	1
1	0	1
1	1	1

24. Which of the following is not a feature in a operating system with GUI interface.
i. Friendly user interface ii. The command should be typed
iii. Windows, Icons can be seen iv. Easy to use

25. What is the tool that can be used to capture image displayed on the screen?
i. Snipping tool ii. Sound Recorder
iii. Character Map iv. On screen key board

26. According to software classification, what is the software type that word processing software belongs to?
i. Application software ii. Utility software
iii. Language translating software iv. System software

27. Which of the following is **not** an example for word processing software?
i. Microsoft Office Word ii. Open Office Writer
iii. Libre office writer iv. Open office calc

28. How many number of bits are required to represent character in uni-code.
i. 4 ii. 7 iii. 8 iv. 16

29. The answer is, when the following binary numbers are arranged in ascending order .
(010110, 011110, 010011)
i. 010110,011110,010011 ii. 010011,011110,010110
iii. 010011,010110,011110 iv. 011110,010110,010011

30. What is the short cut key for the action "undo" ?
i. Ctrl + y ii. Ctrl + Z iii. Ctrl + V iv. Ctrl + X

31. Intersecting a column and a row each other …….. is being created in a excel sheet.
i. Column ii. Row iii. Cell iv. Formula

32. Select the incorrect formula use for the calculations in the spread sheet
i. = average(A1:B2) ii. =Sum(A1:B2)
iii. =Max (A1:B2,A3) iv. =Sum(A1;B3)

33. How many pixels contain in RGB if one color pixel contain 8 bits?
    i. 24 ii. 8 iii. 3 iv. 1024

34. What is the most suitable chart type to interpret the annual income of previous year as a percentage of each export crop in an export company which exports tea, rubber and coconut?
    i. Column chart ii. Bar chart iii. Line chart iv. Pie chart

35. What is the facility for applying a moving design in a presentation, while slides are change?
    i. Slide Layout ii. Slide Design
    iii. Slide Transition iv. Animation

- **Select answers for the question 36 and 37 according to the following database table.**

ItemID	I_Name	Stock
1001	Book	25
1002	File	10

36. How many fields and records are in above table respectively?
    i. 2,3 ii. 3,2 iii. 3,3 iv. 2,4

37. What is the data type which can be used to define the stock field ?
    i. TEXT ii. NUMBER iii. BOOLEAN iv. CURRENCY

38. What is the function to insert new records and to display existing records separately.
    i. Table ii. Query iii. Form iv. Report

39. …….. colour is not include in CMYK colour scheme.
    i. Yellow ii. Black iii. Green iv. Magenta

40. What is the software that can used to edit videos from the application software given below?
    i. Audacity ii. Power sound editor
    iii. Adobe photoshop iv. Windows movie maker

සියලු හිමිකම් ඇවිරිණි / All Rights reserved

Provincial Department of Education NWP Provincial Department of Education NWP Provincial Department of Education NWP Provincial Department of Education - NWP

පළාත් අධ්‍යාපන දෙපාර්තමේන්තුව

Provincial Department of Education - NWP

GIT | E | II

Second Term Test - Grade 12 - 2020

Index No : .....

General Information Technology II

Two Hours

Important
Answer four questions only.

01.

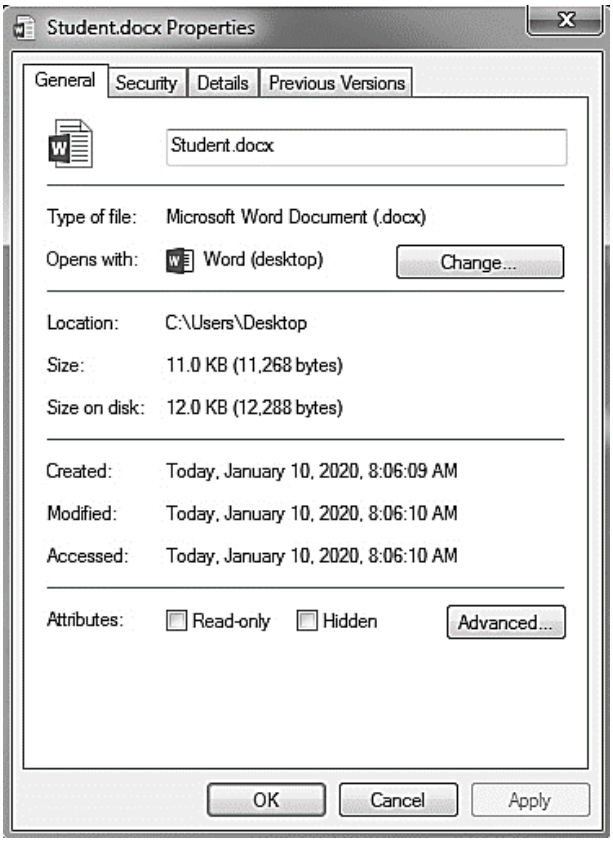

An Operating system is software that used to control the entire process of a computer. Following figure shows the saved file.

a) Write down file name and file extension in the above file. (marks 02)
b) What is the software used to create that file. (marks 02)
c) Remove that file from the saved location and move it in to the created folder “my school” in “ D ”drive of the computer . Write down the steps to follow. (marks 02)
d) Name two useful utility software that are considered tools of an operating system. (marks 02)
e) Write two types of interfaces visible in an operating system. (marks 02)
f) Mention a difference in the two interfaces you mentioned above. (marks 02)

02. a)

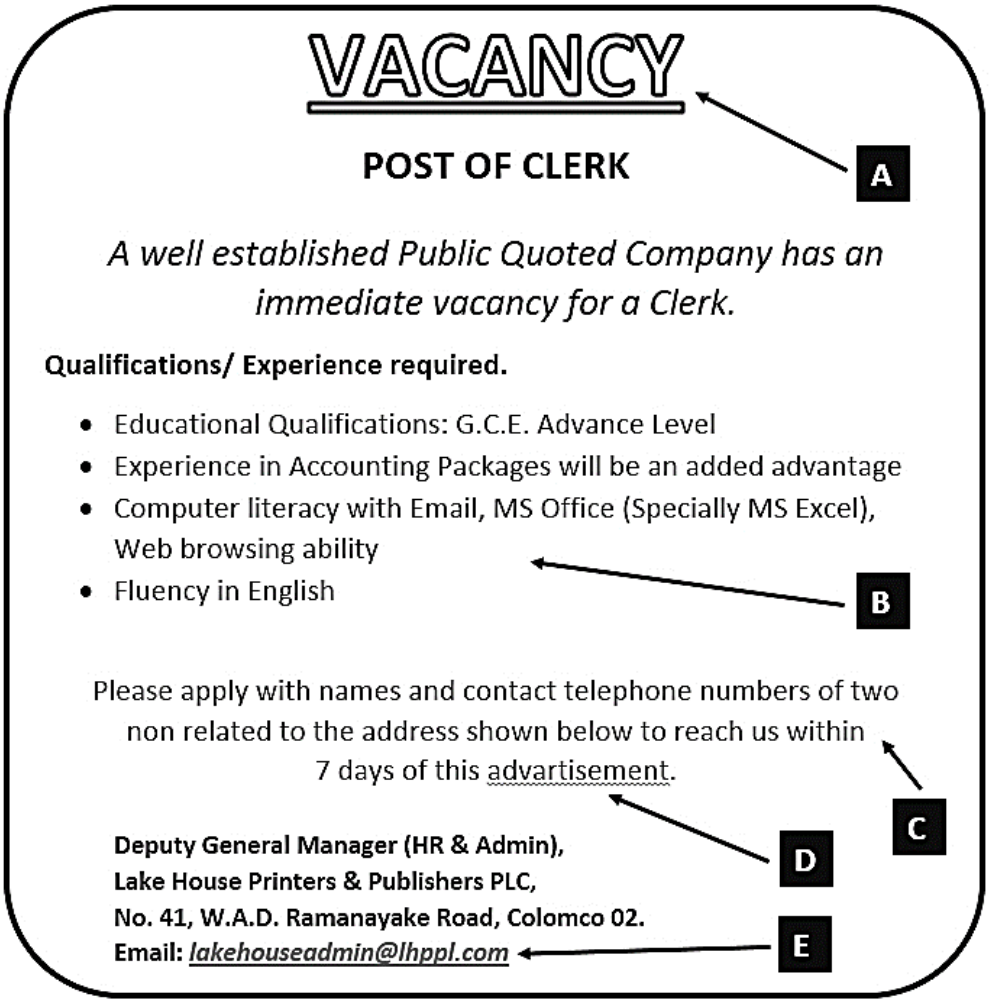

The following is advertisement prepared using word processing software. Answer the questions asked in the box labeled A to E.

VACANCY

POST OF CLERK

A

A well established Public Quoted Company has an immediate vacancy for a Clerk.

Qualifications/ Experience required.

- Educational Qualifications: G.C.E. Advance Level
- Experience in Accounting Packages will be an added advantage
- Computer literacy with Email, MS Office (Specially MS Excel), Web browsing ability
- Fluency in English

B

Please apply with names and contact telephone numbers of two non related to the address shown below to reach us within 7 days of this advertisement.

C

Deputy General Manager (HR & Admin),
Lake House Printers & Publishers PLC,
No. 41, W.A.D. Ramanayake Road, Colomco 02.
Email: *lakehouseadmin@lhppl.com*

D

E

i. What are the text formatting to get the title of A?
ii. What is the tool to get a list as B?
iii. What is the method of aligning paragraph C?
iv. A red line is drawn under the word labeled D. What is the reason for it? What is the tool can be used to fix it?
v. What is the tool used to enter the email address specified in E? (05 marks)

b) The following are some of the commands and tools used in word processing software. Briefly describe what they can do

i. UNDO ii. COPY iii. FIND iv. SORT v. CHANGE CASE (05 marks)

c) What can be done using the following shortcut keys?

i. Ctrl + P ii. Ctrl + N (02 marks)

03. Below spreadsheet segment contains data on monthly sales for the last six months of 2019 of member of 'Sumithuru" farmers' society. Answer the questions using only the cell references.

	A	B	C	D	E	F	G	H
1	Price							
2	Types	Price of a bottle in Rupees						
3	Chilly paste	130.00						
4	Mango chutney	165.00						
5	jam	240.00						
6								
7	Monthly sales report - 2019							
8	Month	Chilly paste	Income	Mango chutney	Income	jam	Income	
9	January	350		175		400		
10	February	400		200		405		
11	March	450		250		475		
12	April	500		340		510		
13	May	250		150		300		
14	June	340		140		325		
15	Total income							
16	Height income							
17	Lowest income							
18	Average income							

i. Name the tool used to display price of a bottle in Rupees in a few rows in the cell B2.
ii. Write down the formula that should be written in C9 to obtain total income of selling chilly paste in January.(your formula should be copy and able to C10 : C14 to calculate the answer) (mark 01)
iii. Write the steps for how to copy the above formula to calculate income of other months. (mark 02)
iv. Write formula using = function1 (cell1: cell2) function to calculate the total sales income of mango chutney of six month for the cell E15. (mark 02)
v. Write formula using = function2 (cell3: cell4) function to find the highest income of chilly paste of six months for the cell C16 (mark 01)
vi. Write formula using = function3 (cell5: cell6) function to find lowest income of jam of six months for the cell G17. (mark 02)
vii. Write a formula that should be written in C18 using = function 4 (cell 8:cell 9 , cell 10 : cell 11 , cell 12 : cell 13) to obtained the average income in a month from the sales of three types of bottles. (mark 02)

04. The library of your school maintains the following type of database to keep records of books in the library, members of the library and books issued by the library.

Book_Table

Book_ID	**Book_Name**	**Author_Name**
3405	Madol Doova	Mr. Martin Wickramasinghe
3406	Hath Pana	Mr. Kumarathunga Munidasa
3407	AmbaYahaluwo	Mr. T.B.Ilangarathna

Student_Table

St_ID	St_Name	Grade
S01	Sanka	6
S02	Hasitha	8
S03	Kumudu	7

Borrowing_Table

St_ID	Book_ID	Borrowed_Date	Lend_Date
S02	3405	2020/02/02	2020/02/10
S01	3407	2020/02/15	

i) Write down two primary keys and their respective table names. (marks 02)

ii) Write down a foreign key and it's respective table name. (marks 02)

iii) Sewwandi who studies in grade 8, obtained the membership on 2020/02/18 and borrowed the novel Madol Doova on that day.

a) What table(s) need(s) to be updated in the database? (marks 02)

b) Write down the updated row(s) of the table(s) in the database and their respective table name(s). (marks 04)

iv) What is the facility in DBMS software , you can use if you want to display the following details of the books which are not returned yet in one table.(Details:-Name of the book, Author, The name of the student who borrowed the book, Grade, Borrowed date) (marks 02)

05. a) Fill the blanks in the following statement related to electronic presentation software.

i. The presentation can be viewed as slide show by pressing the ……. key

ii. Pressing key …… within a slide show will display the white screen

iii. …… is an example for electronic presentation software. (marks 03)

b) Write down two characteristics of good quality presentation. (marks 02)

c)

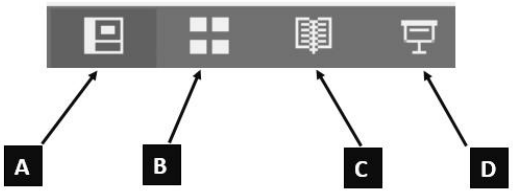

Following are some of the icons in view Tab of MS Power Point Software. Write the names of icons labeled as A,B,C and D from the bracket.

(reading view , slide show , slide sorter , normal view) (marks 02)

d)

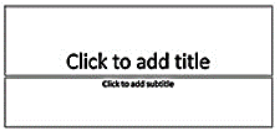

figure 01

Below are some slides that used to create electronic presentation. What is the facility of an electronic presentation software can be used to change the content arrangement of a slide from 1 to figure 2. (marks 01)

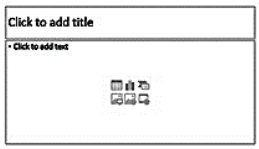

figure 02

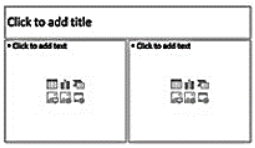

figure 03

e) Write four different multimedia tools which can be included into a slide when creating an electronic presentation. (marks 04)