බස්නාහිර පළාත් අධ්‍යාපන දෙපාර්තමේන්තුව - කොළඹ අධ්‍යාපන කලාපය

மேல் மாகாணக் கல்வித் திணைக்களம் - கொழும்பு கல்வி வலயம்

Western Provincial Education Department – Colombo Educational Zone

දෙවන වාර ඇගයීම - 2017

இரண்டாம் தவணை மதிப்பீடு - 2017

8 ශ්‍රේණිය

தரம் 8

සංගීතය (අපරදිග) I හා II පත්‍රය

சங்கீதம் (மேலைத் தேய) வினாத்தாள்-11

පැය දෙකයි

இரண்டு மணித்தியாலங்கள்

Name .....

Part I

Underline the correct answer.

1.A non singing bird is _____

i.Peacock ii. Mag-pie Robin iii.Mynah iv.Grackle

2.A bird call is similar to a whistle & imitate human speech.

i.Kawda ii. Grackle iii.Koel iv. Parrot

3.

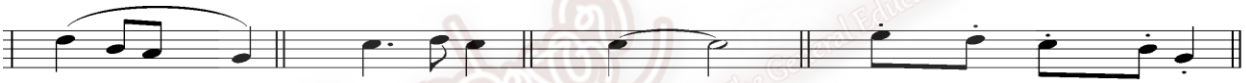

A tied note is

i. ii. iii. iv.

4.Which of the following is not a **definite pitch** percussion instrument

i. Celesta ii. Timpani iii. Cymbal iv. Glockenspiel

5. 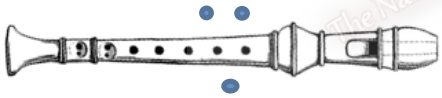 . is i. A ii. D iii. B iv. G

6.

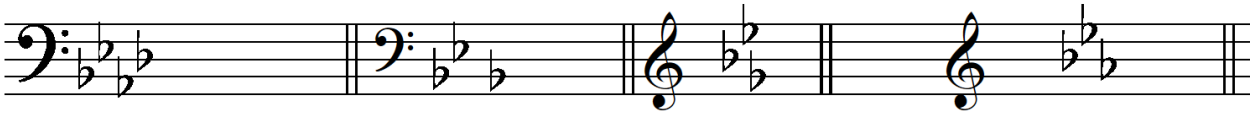

The correct way of writing the key signature of E flat major is

i. ii. iii. iv.

7.The plan of a music piece is

i. Idea ii.Form iii. Notation iv. Format

8.Irregular vibrations produce a i. Noise ii. Tone iii. Melidy iv. Rhythm

9.The enharmonic equivalent of 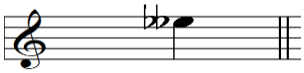 would be

i.D flat ii.D natural iii. D sharp iv. C double sharp

10.The best rhythm for the song “ Edelweiss ” is

i.3/4 ii.4/4 iii.2/2 iv. 6/8

11.One who conducts the orchestra is called the

i. The conductor ii. Leader iii. Monitor iv.Concert master

12. The time signature for 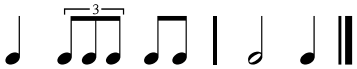

i.4/4 ii.4/8 iii.3/2 iv.3/4

13.A drum used to accompanied Viridu is

i. Getaberaya ii. Rabana iii. Daula iv. Thammettama

14. 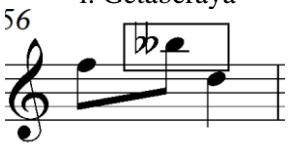

letter name of the circled note is

i.C sharp ii.E flat iii.D double flat iv.B double flat

15.Types of Guitars are

i. Acoustic Guitar ii.Electric Guitar iii. Fleminco Guitar iv. All of them

16.

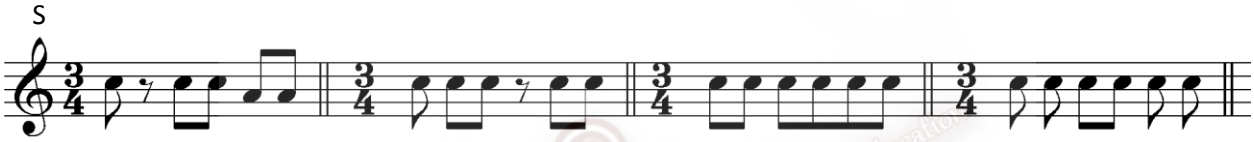

Which of the following is grouped correctly

i. ii. iii. iv.

17.

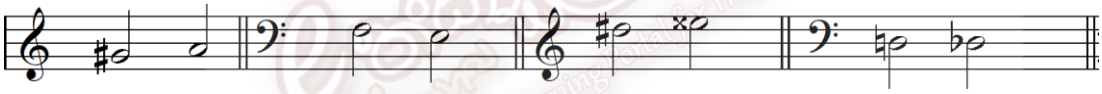

Which of the following has a Chromaric semitone

i. ii. iii. iv.

18.Which of the following composers belong to Classical period

i. Bach, Mozart ii. Mozart, Haydn iii. Handel, Scarlatti iv.Bach , Beethoven

19.Which of the following is a Calypso song

i.Danny boy ii.Jamaican Farewell iii.Oh Susanna iv. Mother of mine

20. 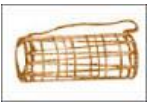 .Name of the srilankan drum is a i. Yakberaya ii. Daula iii. Getaberaya iv. Thammettama

PART II

Answer question no 01 and two others.

01.

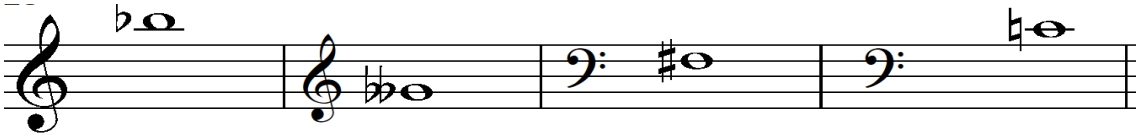

i. Name the following notes. (4 marks)

……

ii.

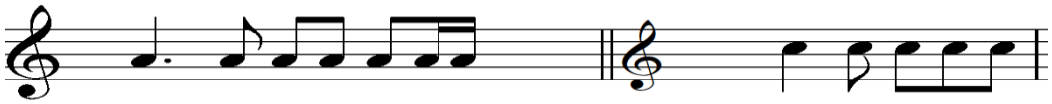

Write the time signature at the correct place (2 marks)

iii.Number the following notes on the key board below as A B C D (2 marks)

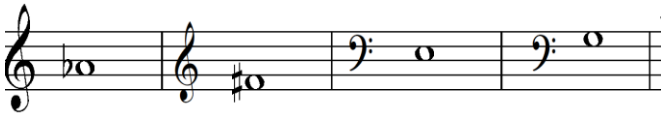

A B C D

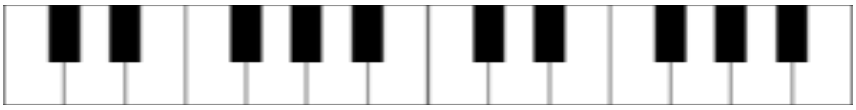

M.C

iv.

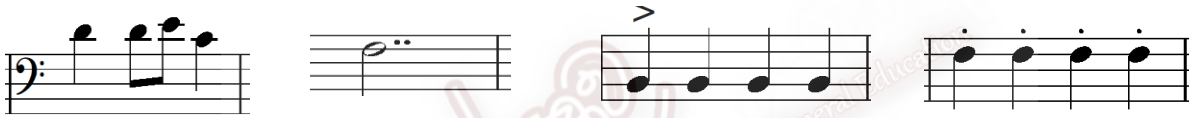

Select and name the suitable term to the following . (2 marks)

Double doted minim , Accent , Staccato , Ledger lines

02.

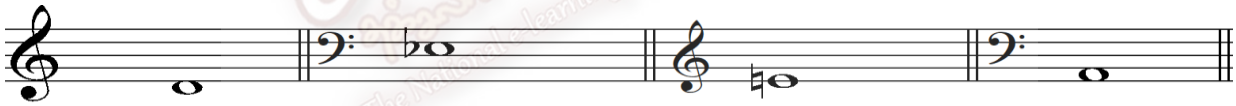

i. Write the following Intervals.(4 marks)

Perfect 5 th Major 3 rd Major 6 th Perfect 4 th

ii.Select the composer of the following works as required.(4 marks)

Beethoven , Mozart , Haydn , Handel

Messiah ……. The clock symphony ……

Fidelio ……. The Magic flute……..

iii.Identify and name the composers from the given clues. (2 marks)

- A composer who loved nature , at the age of 40 , he was almost totally deaf……..
- A composer was a musical prodigy , when began composing at the age of five. …….

03.Write the following scales.

i.

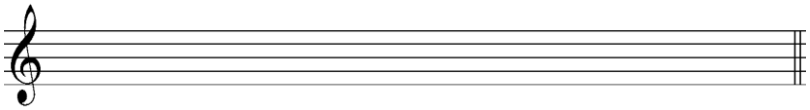

D major ascending in minims, use the key signature (3 marks)

ii.

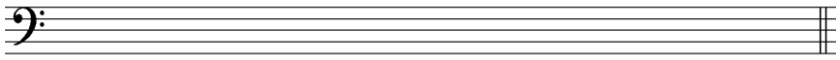

E flat major descending in Semibreves, without key signature (3 marks)

iii.

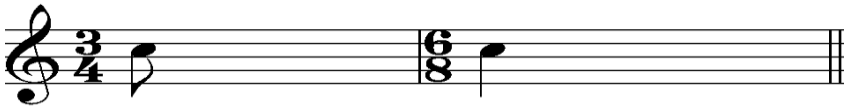

Complete the following bars with rest or rests properly grouped.(2 marks)

iv.Write the key signature as the example (2 marks)

D major	F C
B major	
A flat major	
D flat major	

04.

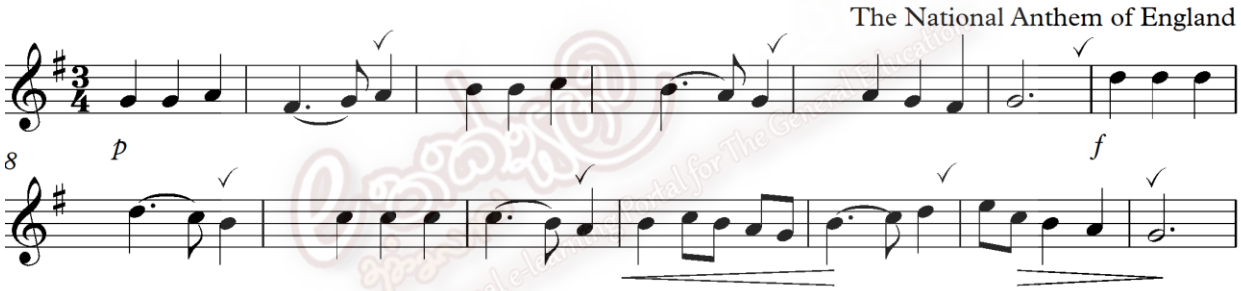

The following music is written for Recorder.Questions are based on the following music.

i.Name the key of the above piece……..

ii.How many dotted crotchets are there in the melody……

iii.Give the English meanings of

p ……..

iv.Explain the time signature of the melody ……..

v.What is the purpose of using √ ……..

vi.The piece should be played at a medium speed. Most suitable tempo mark is

Moderato , Allegro , Andante

vii.Name another intrument to play the above music……

viii.

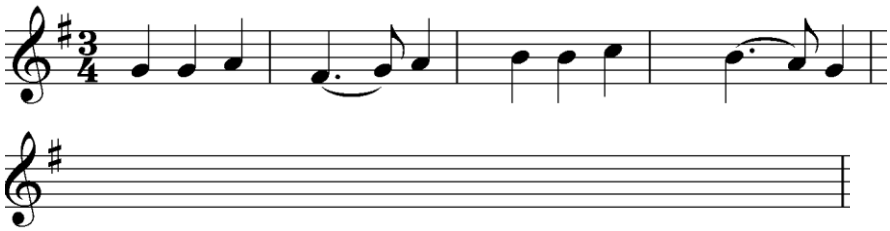

Transpose the first four bars one octave higher in the same clef. (2 marks)

The National e-learning Portal for The General Education