ක්‍රියාකාරකම් පත්‍රිකා

එකතු කරමු. උත්තරය ඉලක්කමෙන් ලියමු.

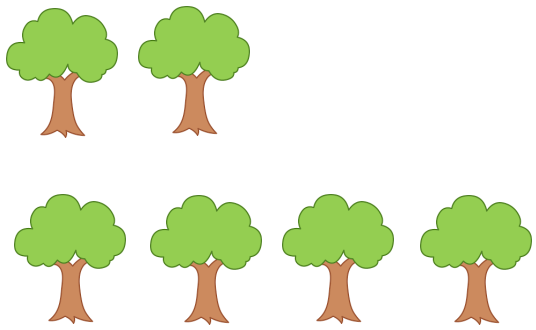

2
+
4

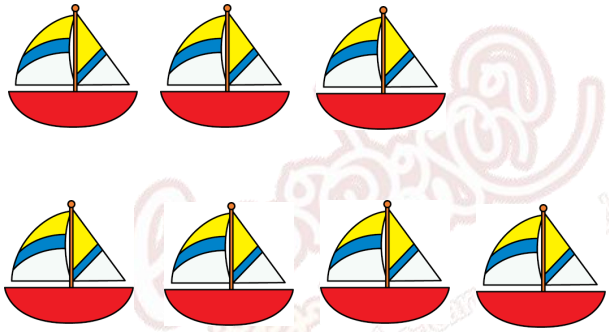

3
+
4

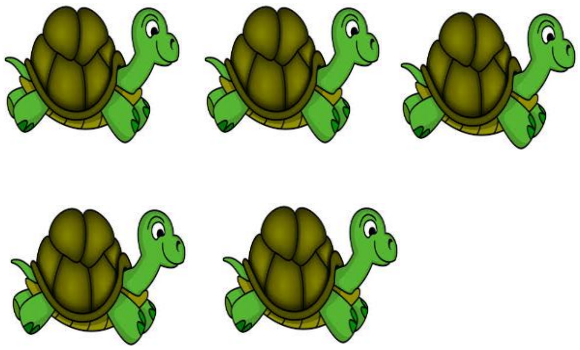

3
+
2