සියලුම හිමිකම් ඇවිරිණි.
All Rights Reserved

Provincial Department of Education North Western Province

THIRD TERM TEST - 2018

Grade 09 **WESTERN MUSIC** **02 hours**

Name / Index No. :

- **Answer all questions**
- **Underline the correct answer.**

Part - I

01. Which of the following is the correct oriental word for middle octave of the key board ?

(i) උච්ච සප්තකය (ii) මධ්‍ය සප්තකය (iii) මන්ද්‍ර සප්තකය (iv) අචල ස්වර

02. The nationality of the composer Fredrick Chopin is,

(i) France (ii) English (iii) American (iv) Polish

03. The instrument called the "Clown of the Orchestra"

(i) Piccolo (ii) Bassoon (iii) Clarinet (iv) Double Bass

04. What is the Italian term for "plucked" ?

(i) Arco (ii) Presta (iii) Largo (iv) Pizzicato

05. Which of the following is a Major Triad ?

(i) ACE (ii) BDF# (iii) GBD (iv) FA^{b}C

06. The name used for the right pedal of the piano

(i) Damper Pedal (ii) Una corda Pedal (iii) Soft Pedal (iv) Sostenuto Pedal

07. Which of the following is a reedless instrument ?

(i) Clarinet (ii) Piccolo (iii) Bassoon (iv) Oboe

08. Who invented the "Piano" ?

(i) Barthalomeus Cristofari (ii) Hector Berlioz

(iii) Richard Strauss (iv) Lois Milan

09.

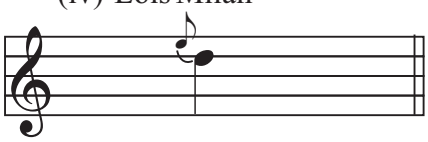

What is the name used for

(i) Mordent (ii) Acciacatura (iii) Appogiatura (iv) Trill

10. What is the English meaning for "Da Capo" ?

(i) From the sign (ii) In time (iii) From the begining (iv) At the end

11. Which of the following is the pattern of the common Rondo ?

(i) ABA (ii) ABACA (iii) ACBAB (iv) ABCA

12.

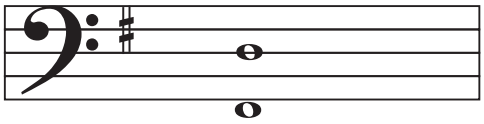

Name the Interval of

(i) Augmented 4th (ii) Major 6th (iii) Minor 6th (iv) Perfect 5th

13.

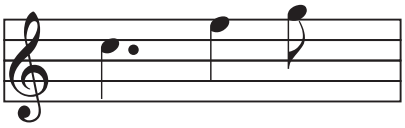

What is the suitable time signature for this rhythm pattern

(i) $\frac{3}{4}$ (ii) $\frac{2}{2}$ (iii) $\frac{4}{4}$ (iv) $\frac{6}{8}$

14.

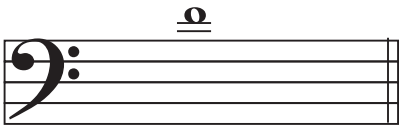

Name this note

(i) D (ii) A (iii) F (iv) G

15. Which of the following composers who composed the "Nutcracker Suit" ?

(i) Igor Stravinsky (ii) Tchaikovsky (iii) F. Mendellsohn (iv) L.V. Beethoven

16. Which of the following is an example for Light Song?

(i) ඕලු පිපිලා (ii) මහා මෙරක් ලෙසට (iii) පාන තියා බුදු සාදුට (iv) දන්නෝ බුදුන්ගේ

17. Which of the following is not a Programme Music ?

(i) William Tell Overture (ii) Carnival of Animal

(iii) The Four Season (iv) March Millitare

18. The most melodious bird is,

(i) Magpie Robin (ii) Jungle fowl (iii) Common Drongo (iv) Parrot

19. Which of the following is the Enharmonic Equavalent of B# ?

(i) D double flat (ii) A double sharp (iii) C sharp (iv) B flat

20. The height or depth of a sound is called.

(i) Tone (ii) Harmony (iii) Pitch (iv) Amplitude

(1 x 20 = 20 marks)

- **Answer only 3 questions including the first question.**

01.

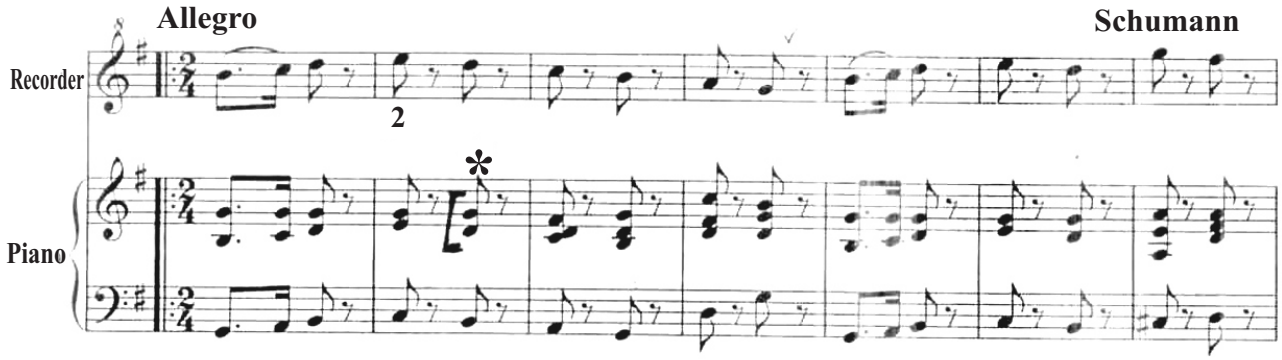

Study the given piece of music and answer the questions given below.

Soldiers March

(i) Name the key of this piece .....(01 mark)

(ii) What is the relative minor of the given key ? .....(01 mark)

(iii) To which period does this composer belong ? (01 mark)

(iv) Name another contemporary composer that belonged to the same period .....(01 mark)

(v) Explain the time signature of this piece.....(01 mark)

(vi) (a) Name the interval marked with asterick (*) in bar 2 .....(01 mark)

(b) Write whether if it is a harmonic or melodic interval .....(01 mark)

(vii) Name the lowest note in the piece .....(01 mark)

(viii)

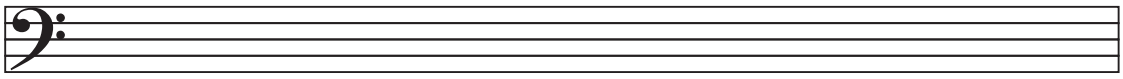

Transpose the Bass Part of the above melody one octave higher .....(02 marks)

02.

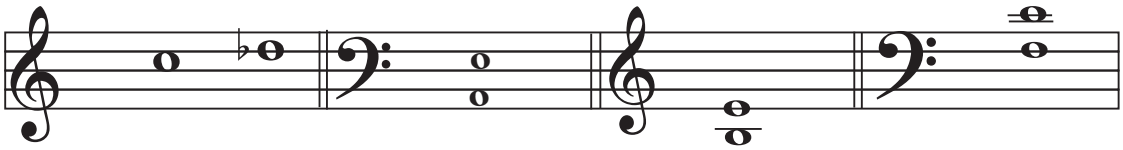

(i) Name the following intervals

.

.....

(1 x 4 = 04 marks)

(ii) Write the nationality and one composition by each of the following composers.

	Name of the Composer	Nationality	Composition
01	Franz Schubert		
02	Franz Lizt		
03	Fredrick Chopin		

(1 x 6 = 6 marks)

03. (i) Answer all questions

(a) Name four woodwind instruments

1 . ..... 2. .....

3. ..... 4. .....

(½ x 4 = 02 marks)

(b) Name the highest pitched woodwind instrument

..... (½ mark)

(c) Give another name for "Timpani" .....(½ mark)

(d) Name an instrument with double reed .....(½ mark)

(e) Which instrument is used to tune the other instruments of the orchestra .....(½ mark)

(ii)

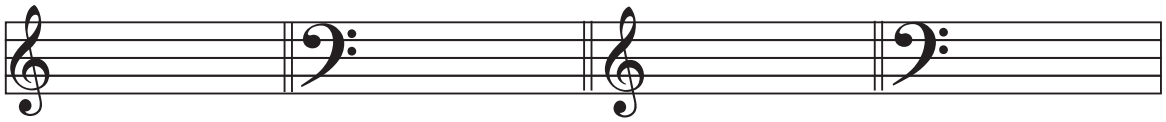

Write the following notes in semiquavers

C Sharp above the staff | D double flat above the staff | G natural below the staff | E double sharp below the staff

(½ x 4 = 02 marks)

(iii)

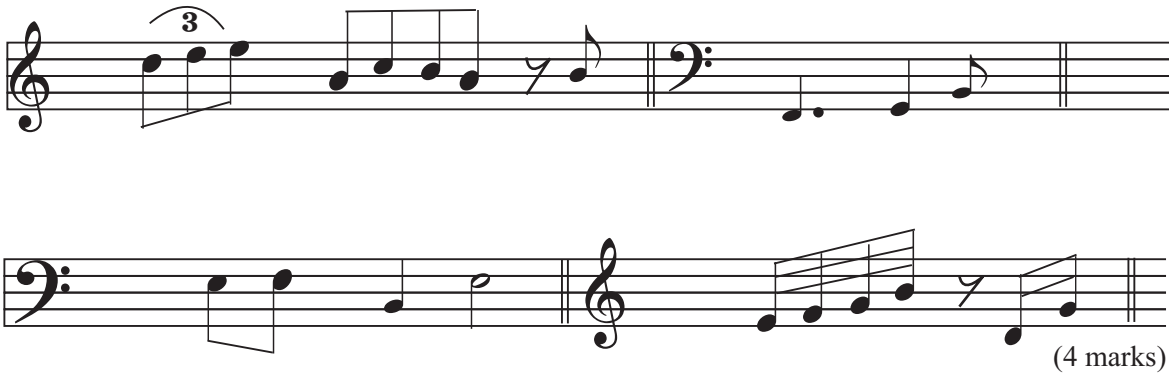

Write the correct time signature

(4 marks)

04.

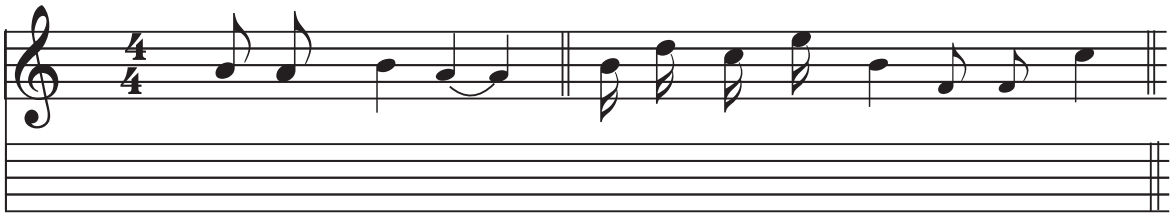

(i) Group the following notes according to the time signature (02 marks)

(ii)

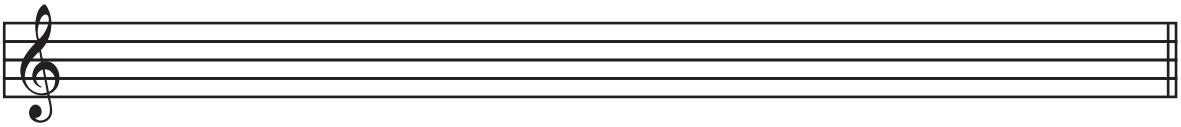

Write D major scale ascending and descending with Crotchets using key signature, and mark the semitones by slurs. (02 marks)

(iii) (a) Which minor key has 4 flats with its key signatures?.....(01 mark)

(b) What is the relative major of C minor?..... (01 mark)

(iv) Write the Italian terms for the following words. (04 marks)

(a) Slow - .....

(b) In singing style - .....

(c) Getting gradually slower - .....

(d) Smoothly - .....

Answer Paper - Part - I

1 - (ii) 2 - (iv) 3 - (ii) 4 - (iv) 5 - (iii) 6 - (i) 7 - (ii) 8 - (i) 9 - (iii) 10 - (iii)
11 - (ii) 12 - (iii) 13 - (iv) 14 - (iii) 15 - (ii) 16 - (i) 17 - (iv) 18 - (i) 19 - (i) 20 - (iii)

(1 x 20 = 20)

Part - II

(01) (i) G major (01 mark)
(ii) E minor (01 mark)
(iii) Romantic Period (01 mark)
(iv) Schubert / Chopin / Tchai kovesky / Lizt / verdi (01 mark)
(v) 2 crochet beats in a bar (01 mark)
(vi) (a) Perfect 4th (01 mark)
(b) harmonic (01 mark)
(vii) G (01 mark)
(viii)

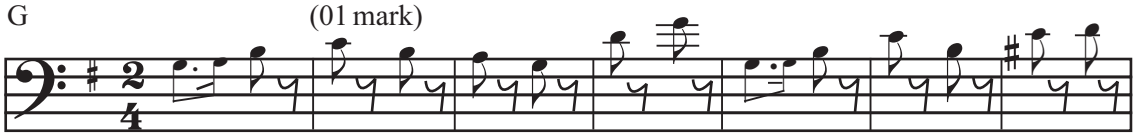

(02 mark)

02. (i) Minor 2nd
(ii) Perfect 5rd
(iii) Perfect 4th
(iv) Major 7th (1 x 4 = 04)
(ii)

	Name of the Composer	Nationality	Composition
01	Franz Schubert	Austrian	The Erl king Millitary March Unfinished symphony The Trout song
02	Franz Lizt	Hungarian	Hungarian Rhapsody Faust Symphony Libestraum / Dante symphony
03	Fredrick Chopin	Polish	51 Mazurkas Minuet waltz The cat waltz Funeral March

(1 x 6 = 6 marks)

03. (i) (a) (i) Piccolo (ii) Flute (iii) Clarinet (iv) Oboe
(v) Bassoon (vi) Cor-Anglais (½ x 4 = 02 marks)
(b) Piccolo (½ mark)
(c) Kettle Drum (½ mark)
(d) Oboe / Bassoon / Cor-Anglais (½ mark)
(e) Oboe (½ mark)

03.

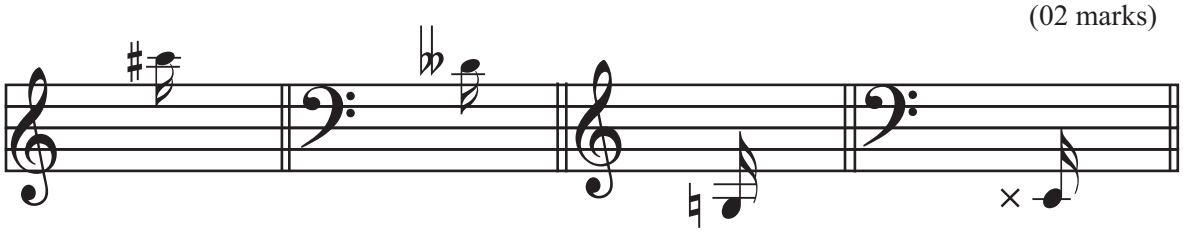

(ii) (02 marks)

C Sharp above The staff	D double flat above the staff	G natural below the staff	E double sharp below the staff

(04 marks)

(iii)

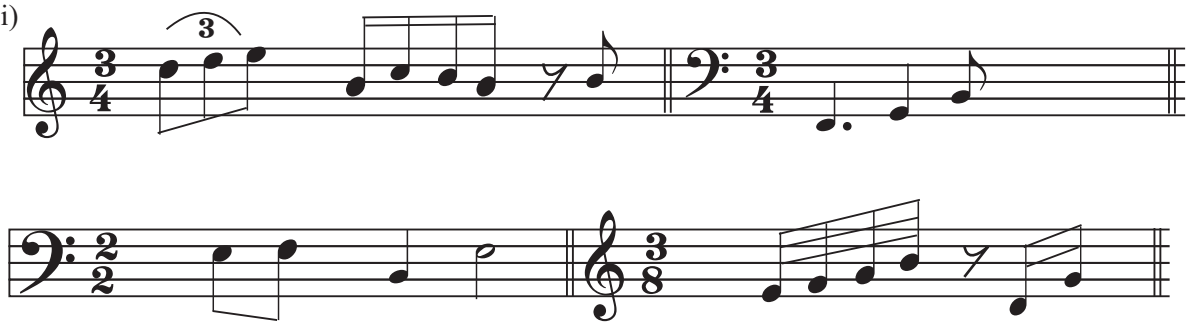

04. (i)

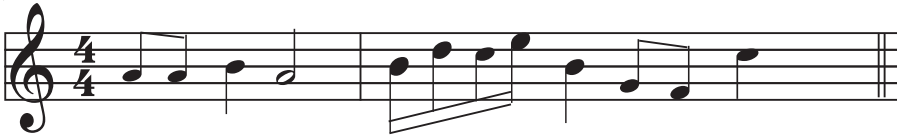

(02 marks)

(ii)

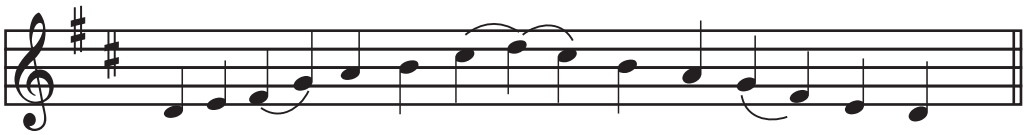

(02 marks)

(iii) (a) F minor (01 mark)
(b) E^{b} major (01 mark)

(iv) (a) Lento
(b) Cantabile
(c) Rallentando
(d) Legato (04 marks)