සියලු හිමිකම් ඇවිරිණි/ All Rights reserved

වයඹ පළාත් අධ්‍යාපන දෙපාර්තමේන්තුව
Provincial Department of Education - NWP

41 E I

පළමු වාර පරීක්ෂණය - 11 ශ්‍රේණිය - 2018

First Term Test - Grade 11 - 2018

Index No ..... **Western Music I** Time : One Hour

- **Underline the correct answer**

01. What are the tuning notes of the violin?
(i) C, G,D, A (ii) E,A,D,G (iii) G,D,A,E (iv) G,D,A,C

02. Intervals more than an octave are called ……
(i) Simple (ii) Compound (iii) Diminished (iv) Augmented

03. Which of the following is correct way of writing quintuplet?
(i) 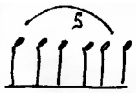 (ii) 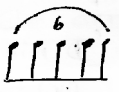 (iii) 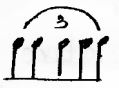 (iv) 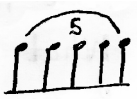

04. Which of the following is a chromatic Semitone
(i) E-F (ii) B-C (iii) A-A# (iv) F-G^{b}

05. Which oriental note is equal to 'Soh'
(i) Pa (ii) Dha (iii) Ni (iv) Sa

06. A Sound producing agent like reeds
(i) Lungs (ii) Vocal Chords (iii) Mouth (iv) Nose

07. Which combinations of intervals will give a major triad.
(i) Ma 3rd + P_ 5th (ii) mi 3rd + P 5th (iii) Ma 3rd + Aug 5th (iv) mi 3rd + Dim 5th

08. Which of the following is a Brass wind Transposing instrument?
(i) oboe (ii) Flute (iii) Tuba (iv) Trumpet in B^{b}

09. Which the following indicates four dotted beats?
(i) 4/4 (ii) 4/2 (iii) 6/16 (iv) 12/16

10. Who is the "Shakes pier of Music'?
(i) Mozart (ii) Beethovan (iii) Haydn (iv) Bach

11.

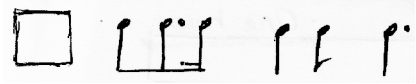

Which time is suitable for this rhythm?

(i) 6/8 (ii) 6/16 (iii) 9/8 (iv) 9/16

12. Which two chords does the imperfect cadence consists of?
(i) I – V (ii) V – I (iii) IV - V (iv) V – VI

13. What is the meaning of 'Arco'
(i) Plucked (ii) Play near the bow (iii) With the bow (iv) Smoothly

14. Which of the following is a Composer of the Romantic Period?
(i) Bach (ii) Haydn (iii) Schubert (iv) Gershwin

15. What is the relative major of 'D minor' ?
(i) B major (ii) A major (iii) $F^{\#}$ major (iv) F major

16. Who wrote '48 preludes and Fuges' ?
(i) Beethoven (ii) Bach (iii) Brahams (iv) Britten

17. Which of the following is an upcountry "Vannam" ?
(i) "Ragupathi Ragava" (ii) "Varamathi Suba Charithe'
(iii) " Onna Male Oya Namala" (iv) "Giren Girata Pena Legum Soya'

18. Which voice is between the tenor and the Bass
(i) Baritone (ii) Semitone (iii) Alto (iv) Tenor

19. In four part writing, which note of a chord is the best to be doubled?
(i) 5th (ii) 3rd (iii) root (iv) 7th

20. 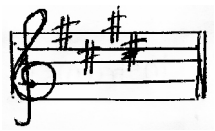
Which of the following scale is suitable for this key signature
(i) C minor (ii) $C^{\#}$ minor (iii) E minor
(iv) E^{b} minor

21. 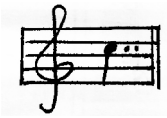
How many semiquaver pulses are there in this note?
(i) 7 (ii) 8 (iii) 6
(iv) 5

22.

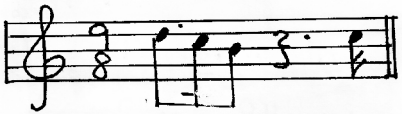

Which of the following would be inserted below the asterisk to complete this bar ?

(i) (ii) (iii) (iv)

23.

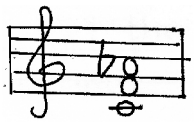

How best you describe the Following triad ?

(i) Major 1st inversion (ii) Major 2nd inversion
(iii) Minor 2nd inversion (iv) Minor root position

24.

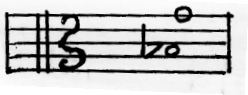

Which of the Following would be the inversion of the given interval?

(i) Diminished 3rd (ii) Minor 3rd (iii) Augmented 3rd (iv) Major 3rd

25. Which of the following composers an American pianist and a Composer of popular song and Musicals?
(i) Stravinsky (ii) Chopin (iii) Prokofiev (iv) Gershwin

26. Which of the following instruments used for Nurthi
(i)Violin, Harmonium, Thabla (ii) viola, Accordion, Dolki
(iii) Violin, Trombone, Maddalaya (iv) Violin, Thabla, Clarinet

27.

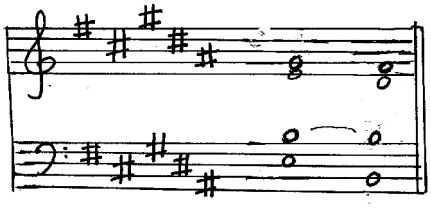

How best would you describe the following Cadence?

(i) Perfect in B major
(ii) Imperfect in B major
(iii) Perfect G# minor
(iv) Plagle in B major

28.

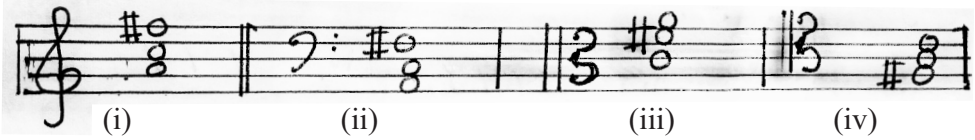

Which of the following is the Second inversion Supertonic triad of E minor?

(i) (ii) (iii) (iv)

29.

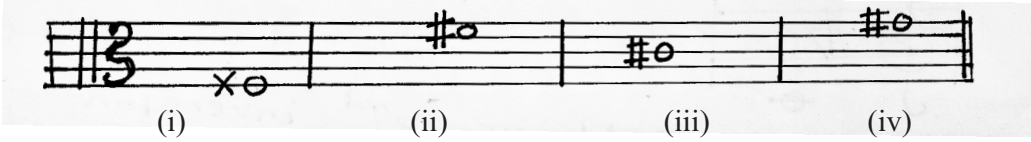

Which note is not Found in the Scale of G # harmonic minor?

(i) (ii) (iii) (iv)

30.

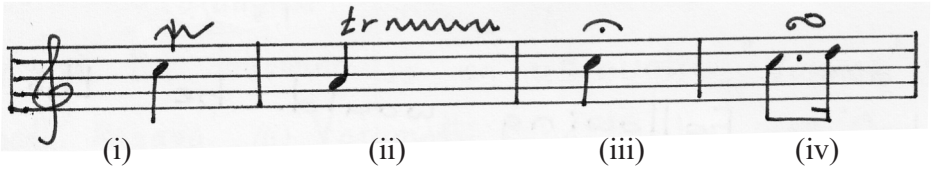

Which of the Following is not a decoration of a melody?

(i) (ii) (iii) (iv)

31. Which would be the Bass instrument in a String quartet?
(i) Second Violin (ii) Viola (iii) Double bass (iv) Cello

32. Which Composition is belonging to the period of impressionism?
(i)Anna Magdalena note book (ii) Creation
(iii) Magic Flute (iv) Sumberd cathedral

33. Where do u find the metronome speed mark at a musical Score ?
(i) on the top of the page (ii)on the top left of the age
(iii)on the top right of the page (iv) At the end of the page

35. Which instrument is known as 'Fagotto' in Italy
(i) Bassoon (ii) Flute (iii) Cor - Anglais (iv) Piccolo

36. Which of the following not be appropriate at a music concert ?
(i) To be in your seat before it begins (ii) To applause when it is over
(iii) To be silent when it has started (iv) To applause after each movement of a symphony

37. Music sung on the same part is called.
(i) Semitone (ii) Unison (iii) Tone (iv)interval

38. Which of the Following accidentals would lower D^b by a Chromatic Semitone'
(i) D Flat (ii) D sharp (iii) D Double Flat (iv) D Double Sharp

39. According to which instrument will the instruments of an orchestra be tune ?
(i) Horn (ii) Oboe (iii) Trumpet (iv) Violin

40.

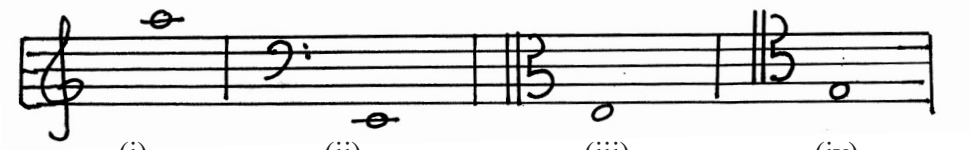

Which of the Following is the odd one out?

(i) (ii) (iii) (iv)

* * *

සියලු හිමිකම් ඇවිරිණි/ All Rights reserved

වයඹ පළාත් අධ්‍යාපන දෙපාර්තමේන්තුව
Provincial Department of Education - NWP

41	E	II

පළමු වාර පරීක්ෂණය - 11 ශ්‍රේණිය - 2018

First Term Test - Grade 11 - 2018

Index No ..... **Western Music II** Time : Two Hour

- **Answer only five questions including the question number 01.**

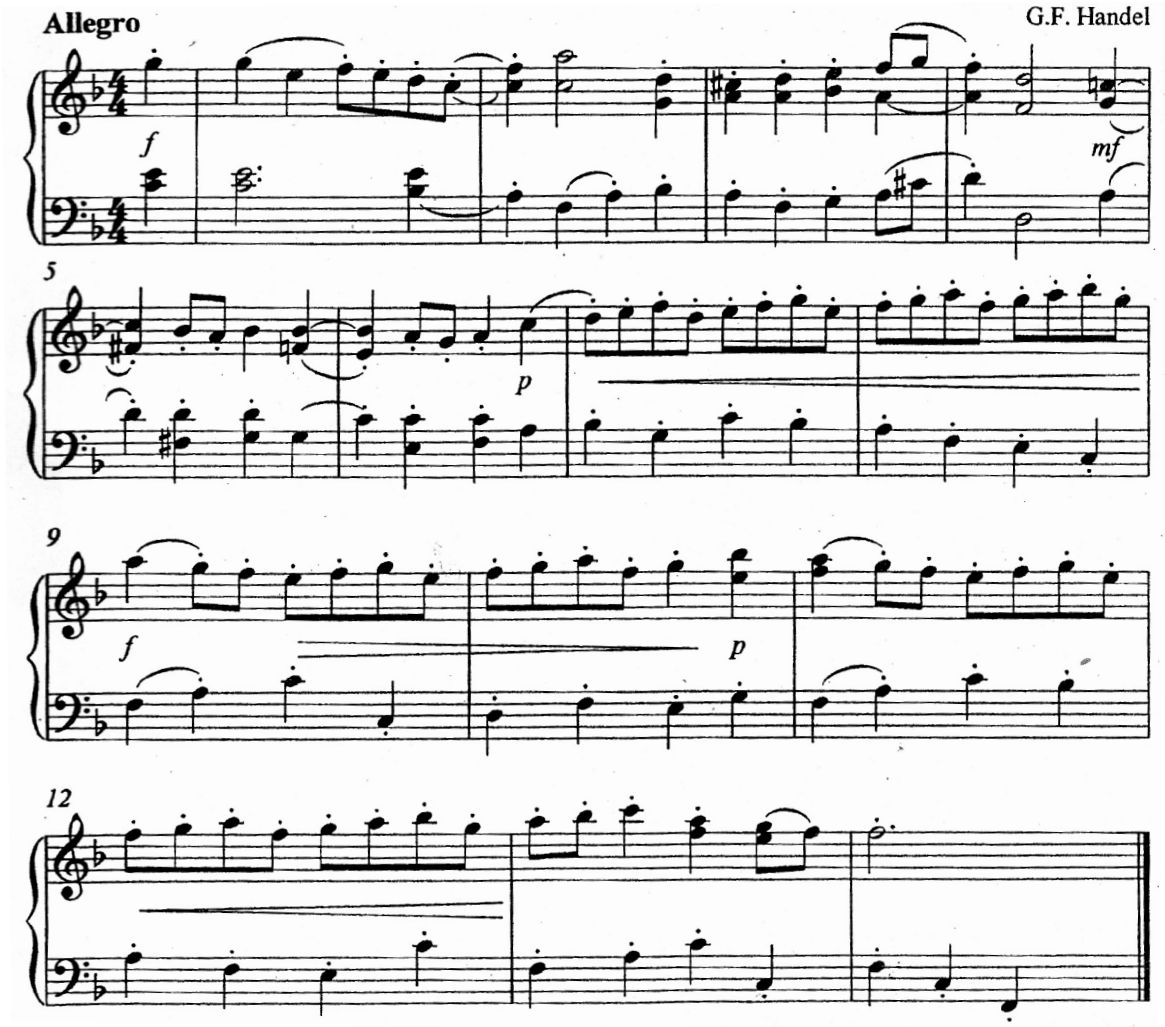

1. Name the key of this extract of music
2. What is the relative major/ minor of the key
3. Mark the place where the key is changed (modulated)
4. Describe the time – signature of the piece of music ?
5. This Piece is played mainly legato or staccato ?
6. Who is the composer of this music ?
7. To which period does this composer belong ?
8. Name a Contemporary Composer of this period.
9. Name the Cadence at the end of the music?
10. Give the English meaning of the sign between bar 7th and 8th?
11. What is the meaning of Allegro ?
12. What is the enharmonic equivalent of the last note of the extract?

(12 marks)

SECTION - A

2. a.

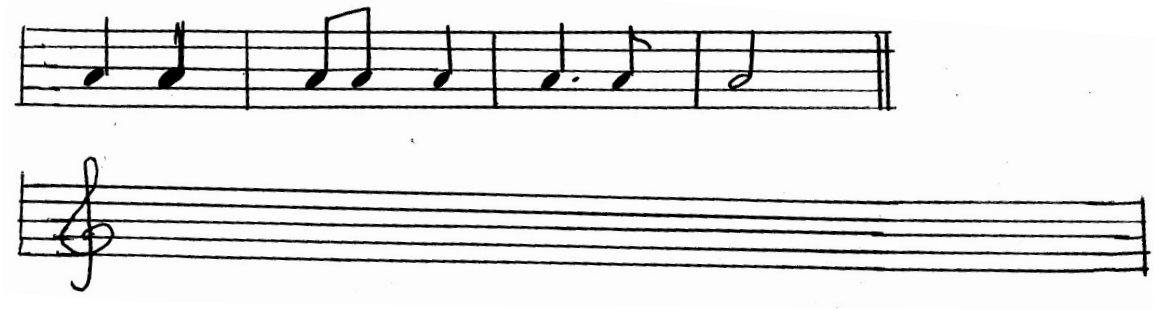

Write the scale of $F^{\#}$ major upwards using the given rhythmic pattern with the Correct key Signature and time - signature.

b.

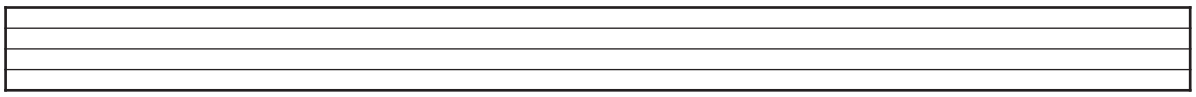

Write the scale of G minor descending without key – signature in Crotchets use the F clef

c.

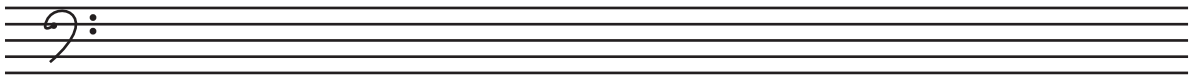

Write the melodic minor scale of B minor one octave ascending and descending with key - signature mart Semitones with slurs

(12 marks)

3.

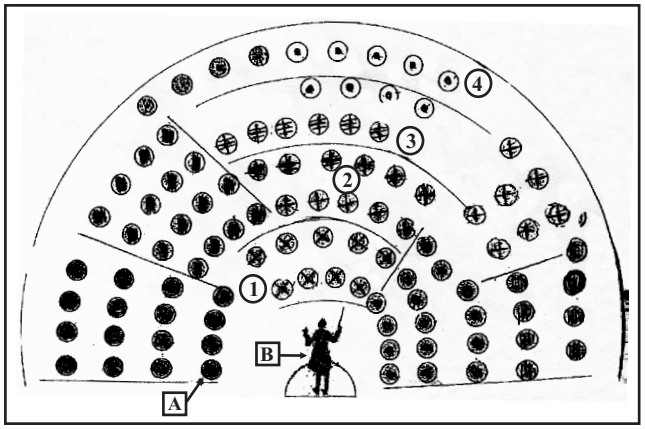

This is the typical arrangement of instruments in an orchestra. Answer the questions according to the given picture

a) Name the person indicated by the letter "A" …….....

b) Name the person indicated by the letter ''B" …….....

c) i. The lowest pitched brass instrument …….....

ii. The highest pitched instrument of the orchestra ……..

d) An Instrument having a slides …….....…….....

(4 marks)

e) Name the Sections of the orchestra indicated by the numbers 1, 2, 3 & 4 and Name an Instrument of each section.

1. ....
2. ....
3. ....
4. .... (4 marks)

f) Describe any orchestral instrument of your own Choice.

.....
.....
.....
.....

(4 marks)

4. a. Write a rest or rests to Fill the following bars according to the time - signatures

(i)

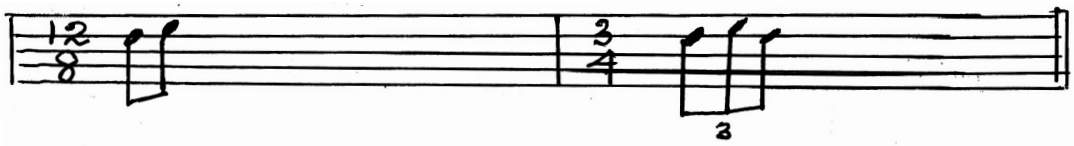

(ii)

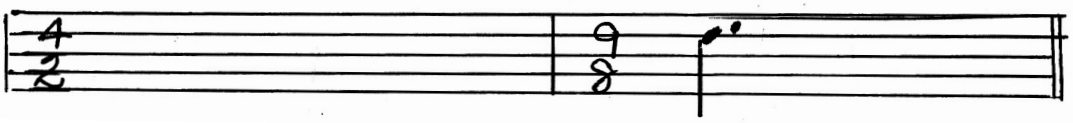

b.

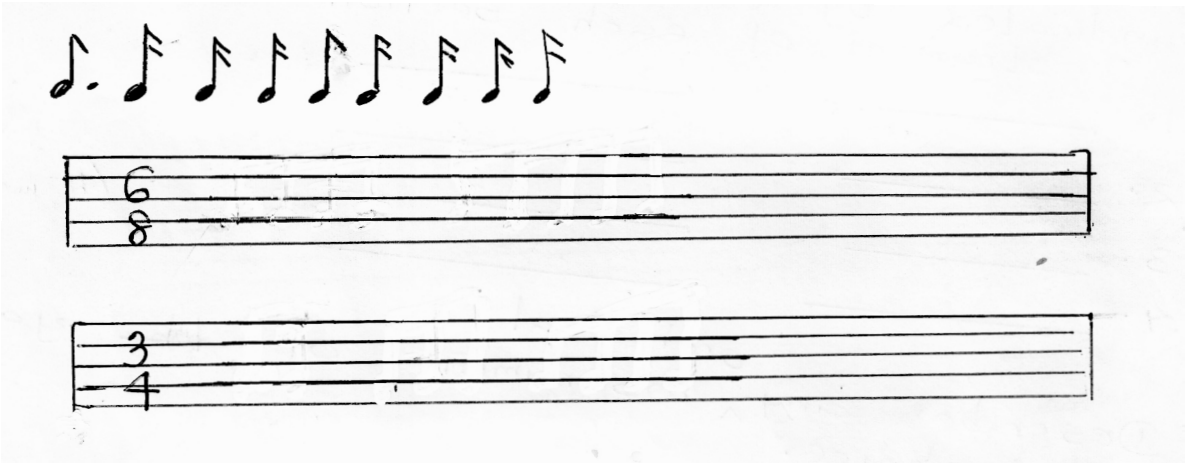

Correctly group these notes according to the given time - signature

c.

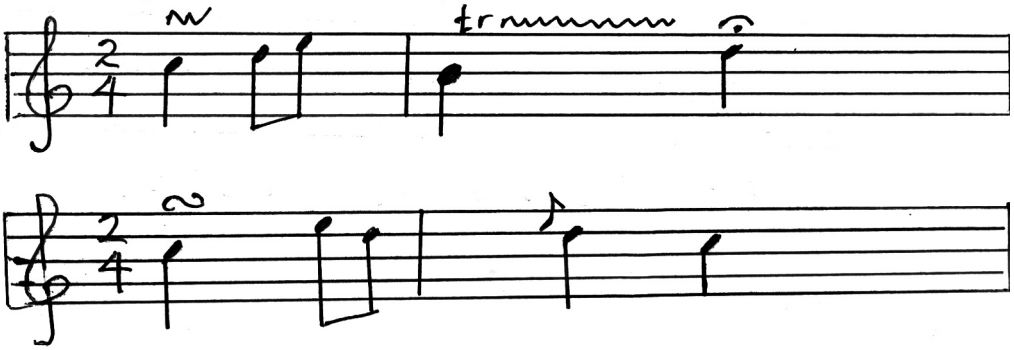

Name the Following ornaments

a) ..... b) .....

c) ..... d) .....

SECTION - B

5. a)

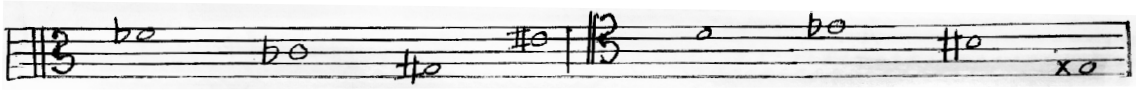

Name the Following notes

b)

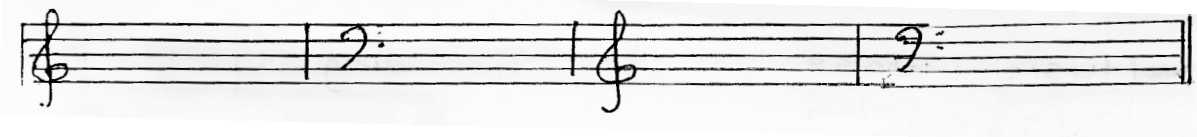

Write the Following triads using the Correct key - signature

1st inversion tonic – triad of D minor	2nd inversion dominant triad of A major	root position Supertonic triad of G minor	1st inversion Subdominant triad of B minor

c) Name the given intervals

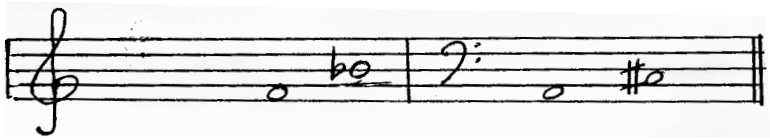

Write the inversion of the above intervals and name

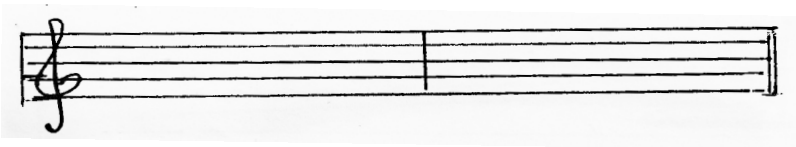

(12 marks)

6. Name the Correct answer from the numbered
   a. list below and mark the number in the space provided to suit the given statement.

A	Polish composer wrote mainly for piano	
B	A play set to music with scenery costumes and acting	
C	A work Beethoven dedicated to a Female admire	
D	The Composer George Gershwin composed	

1) Fur Elise 2) chopin 3) Rhapsody in blue 4) opera

b) Match A with B

A		B
1. Music Composed giving way to emotional Feelings.		A. Baroque period
2. Unusual time – signatures such as 5, 7 ect were introduced 4, 4		B. Classical period
3. Music was written according to a plan		C. Romantic Period
4. Music was purly polyphonic or contrapuntal		D. Modern Period

c) write a short account about a Composer who wrote 182 overture.

.....
.....
.....
.....
.....

(12 marks)

7. a) i. what is the name given to the plan or design in music? .....
   ii. What is ABA plan .....
   iii. Name a work having ABACA Plan .....
   iv. Which of the following features is found in A, B, A2 C A3 Form .....

b) i. Name two light Song of the present Sri Lanka and name the singer .
   1. ....
   2. ....

c) Briefly describe one of the following topics given below
   1. Cadences 2. opera (12 marks)

.....
.....
.....
.....

First Term Test - 2018
Western Music - Grade 11
Answers (Paper I)

1 - iii	2 - ii	3 - iv	4 - iii
5 - i	6 - ii	7 - i	8 - iv
9 - iv	10 - ii	11 - iii	12 - i
13 - iii	14 - iii	15 - iv	16 - ii
17 - iv	18 - i	19 - iii	20 - ii
21 - i	22 - ii	23 - iii	24 - iii
25 - iv	26 - i	27 - iv	28 - iii
29 - ii	30 - iii	31 - iii	32 - ii
33 - iii	34 - i	35 - iv	36 - ii
37 - ii	38 - iii	39 - ii	40 - i

Part II

1. 1. F major
   2. D minor
   3. circle the place/ bar
   4. 4 crotchet beats in a bar
   5. Staccato
   6. G F Tlandel
   7. Baroque period
   8. J.S. Bach or nay other
   9. Perfect Cadence
   10. Gradually getting louder / gradually increasing in tone (12 marks)

2. a. 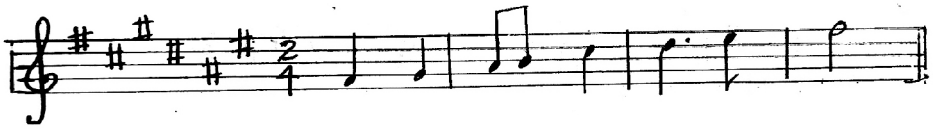 (4 marks)

   b. 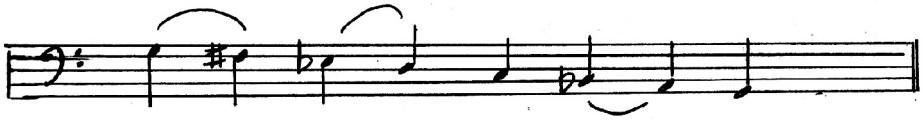 (4 marks)

   c. 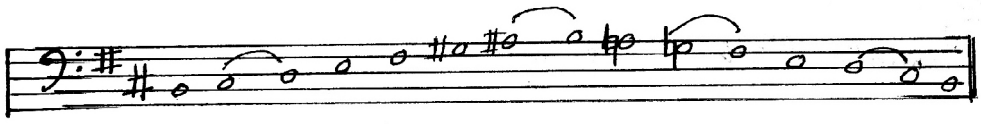 (4 marks)

   (12 marks)

3. a. Concert Master / leader of the orchestra
   b. Conductor
   c. i. Tube ii. Piccolo (4 marks)
   d. Trombone
   e. 1. String - .....
      2. Wood wind - ..... (4 marks)
      3. Brass wind - .....
      4. Percussion - .....
   f. Describing any instrument (4 marks)
   (12 marks)

4. A. i. 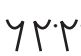 (ii 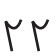 (iii) 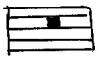 (iv) 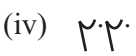

   B. 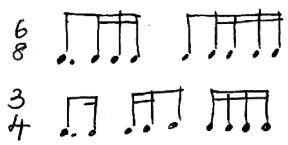

c. a) mordent b) trill c) Turn d) Appoggiatura

5. a) F^{b} m-c^{b} $G^{\#}$ $E^{\#}$ D E^{b} $B^{\#}$ EX

b)

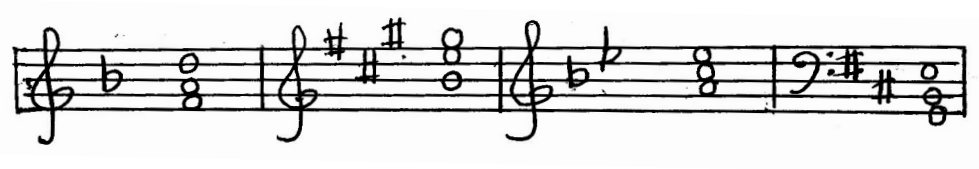

c)

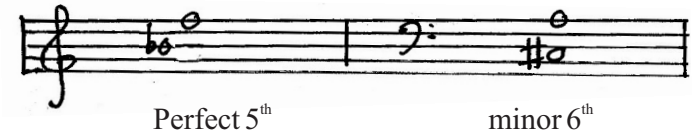

Perfect 4th major 3rd

Perfect 5th minor 6th

6. a)

A	2
B	4
C	1
D	3

b)

1	C
2	D
3	B
4	A

c) Peter llyich Tchaikovsky
Born in 1840 he is a Russian Composer His First Ballet is swanlake (1877). His magnificent "Sleeping Beauty (1890) and his master piece of orchestral 'Nutcracker (1892) He died in 1893.

07. a) i. Form
ii. Ternary Form
iii. Fur Elise, Gypsy Rondo, Humoresque
iv. Episode

b) Shanta MayRa yame - W. D Amaradeva
Sudu Hamine - Nandamalani
Bindu Bindu Ran - W.A. Amaradeva or any other Suitable.....

c) <u>Cadences</u>
1. It is similar to punctuation marks in a Composition. These are points of rests indicated by chords and are used at the end of musical phrases, or Sentences
2. An opera is a drama sung to orchestral accompaniment It includes acting dance, scenery and costumes. An opera's characters and plot are revealed through song rather than speech used in an ordinary drama.

* * *

සියලු හිමිකම් ඇවිරිණි/ All Rights reserved

පළමු වාර පරීක්ෂණය - 11 ශ්‍රේණිය - 2018

First Term Test - Grade 11 - 2018

Western Music - Practical Paper

Practical Activity
(Teacher may select any melody)

01. sing a song given in the syllabus.
    1. pitch
    2. Diction
    3. Rhythm
    4. Expression
    5. Presentation (10 Marks)

02. A Prepared piece - recorder
    (a) 1. Correct Notes
        2. Fluency
        3. Expression
        4. Rhythm
        5. Presentation (10 Marks)
    (b) Two scales on recorder (10 Marks)

03. Choice piece (any instrument)
    1. Correct Notes
    2. Expression
    3. Fluency
    4. Rhythm
    5. Presentation (10 Marks)

04. Two scales on piano. (10 Marks)

05. Sight reading on teachers's choice. (10 Marks)

06. Sight singing on teacher's choice. (10 Marks)

07. Read and clap a Rhythm. (10 Marks)

08. Rhythm

		1	2	3	4	5
1	Duple					
2	Triple					
3	Quadruple					
4	Compound Duple					

(10 Marks)

09. Listen and Identify the triads.

	1	2	3	4	5
Major					
Minor					

(10 Marks)